***CP230 – Problem Set 6***

*Problem 3.1 [H&H]*

**Exercise 3.1**

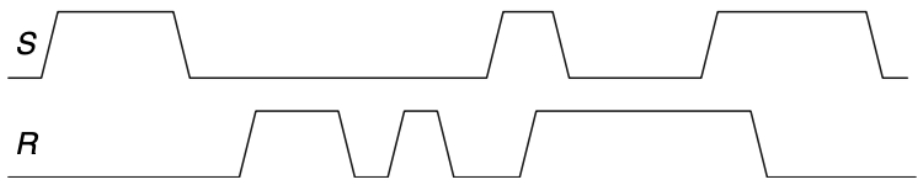

**Figure 3.61 Input waveforms of SR latch for Exercise 3.1**

*Problem 3.3 [H&H]*

Given the input waveforms shown in Figure 3.61, sketch the output, Q, of an SR latch.

**Exercise 3.3**

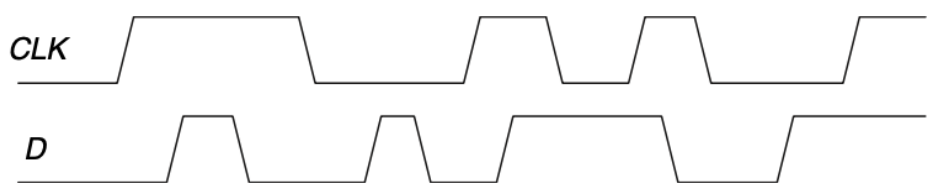

**Figure 3.63 Input waveforms of D latch or flip-flop for Exercises 3.3 and 3.5**

*Problem 3.4 [H&H]*

Given the input waveforms shown in Figure 3.63, sketch the output, Q, of a D latch.

**Exercise 3.4**

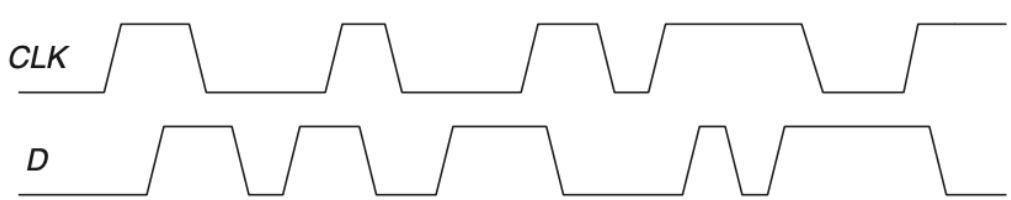

**Figure 3.64 Input waveforms of D latch or flip-flop for Exercises 3.4 and 3.6**

*Problem 3.5 [H&H]*

Given the input waveforms shown in Figure 3.64, sketch the output, Q, of a D latch.

**Exercise 3.5** Given the input waveforms shown in Figure 3.63, sketch the output, $Q$, of a D flip-flop.

*Problem 3.6 [H&H]*

**Exercise 3.6** Given the input waveforms shown in Figure 3.64, sketch the output, $Q$, of a D flip-flop.